Algebra 1 Quick-Quiz-12202023

Question 1.

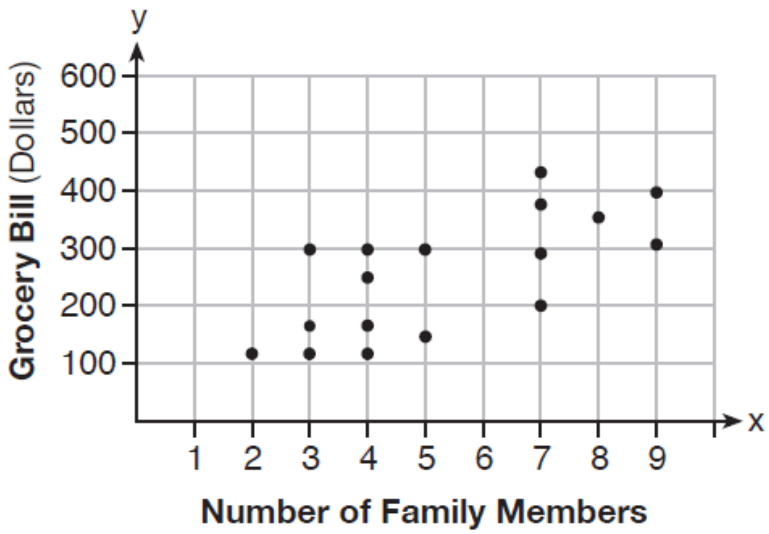

The scatter plot below shows the relationship between the number of members in a family and the amount of the family's weekly grocery bill.

The most appropriate prediction of the grocery bill for a family that consists of six members is

(1) \$100
(2) \$300
(3) \$400
(4) \$500

Question 2

The function $g(x)$ is defined as $g(x) = -2x^2 + 3x$. The value of $g(-3)$ is

(1) -27
(2) -9
(3) 27
(4) 45

Question 3.

Which expression results in a rational number?

(1) $\sqrt{121} - \sqrt{21}$

(2) $\sqrt{25} \bullet \sqrt{50}$

(3) $\sqrt{36} \div \sqrt{225}$

(4) $3\sqrt{5} + 2\sqrt{5}$

Question 4.

The math department needs to buy new textbooks and laptops for the computer science classroom. The textbooks cost \$116.00 each, and the laptops cost \$439.00 each. If the math department has \$6500 to spend and purchases 30 textbooks, how many laptops can they buy?

(1) 6

(2) 7

(3) 11

(4) 12

Question 5.

What is the solution to the equation $\frac{3}{5}\left(x + \frac{4}{3}\right) = 1.04$?

(1) $3.0\overline{6}$

(2) 0.4

(3) $-0.4\overline{8}$

(4) $-0.709\overline{3}$

Question 6.

The area of a rectangle is represented by $3x^2 - 10x - 8$. Which expression can also be used to represent the area of the same rectangle?

(1) $(3x + 2)(x - 4)$

(2) $(3x + 2)(x + 4)$

(3) $(3x + 4)(x - 2)$

(4) $(3x - 4)(x + 2)$

Question 7.

Which relation does *not* represent a function?

x	1	2	3	4	5	6
y	3.2	4	5.1	6	7.4	8.8

(1)

$y = 3\sqrt{x+1} - 2$

(3)

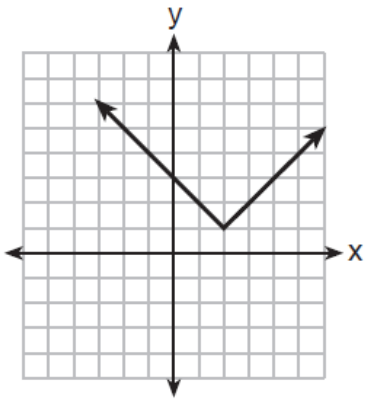

(2)

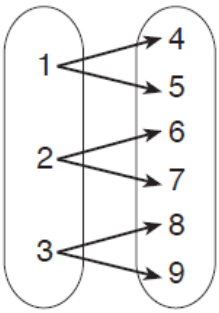

(4)

Question 8.

Britney is solving a quadratic equation. Her first step is shown below.

Problem: $3x^2 - 8 - 10x = 3(2x + 3)$
Step 1: $3x^2 - 10x - 8 = 6x + 9$

Which two properties did Britney use to get to step 1?

I. addition property of equality
II. commutative property of addition
III. multiplication property of equality
IV. distributive property of multiplication over addition

(1) I and III
(2) I and IV
(3) II and III
(4) II and IV

Question 9.

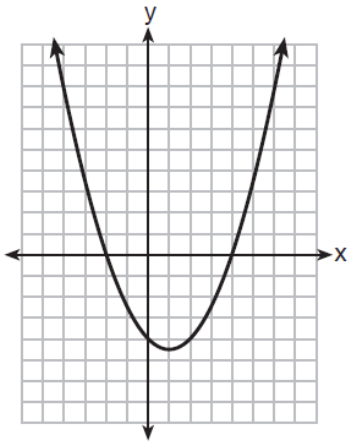

The graph of $y = \frac{1}{2}x^2 - x - 4$ is shown below. The points $A(-2,0)$, $B(0,-4)$, and $C(4,0)$ lie on this graph.

Which of these points can determine the zeros of the equation $y = \frac{1}{2}x^2 - x - 4$?

(1) A, only
(2) B, only
(3) A and C, only
(4) A, B, and C

Question 10.

Given the parent function $f(x) = x^3$, the function $g(x) = (x - 1)^3 - 2$ is the result of a shift of $f(x)$

(1) 1 unit left and 2 units down

(2) 1 unit left and 2 units up

(3) 1 unit right and 2 units down

(4) 1 unit right and 2 units up

Bonus Question

Question 11 a.

Find the zeros of $f(x) = (x - 3)^2 - 49$, algebraically.

Question 11 b.

Nancy, Bryan, and Jamie combined their money to purchase a laptop. Together they paid a total of $490 for the laptop, including tax.

- Nancy paid $50 more than Bryan paid.
- Bryan paid twice as much as Jamie paid.

How much did Nancy pay?

A. $108

B. $176

C. $226

D. $295