Jefferson Lab
HOME | SEARCH | CONTACT JLAB

Privacy and Security Notice

Science Education

Education Home | Teacher Resources | Student Zone | Games & Puzzles | Programs & Events | Search Education

Virginia State Standards of Learning

Science, Math and Technology Practice Tests

Question Number 20 of 40 - Algebra I

Which of the following represents the graph of a function?

F

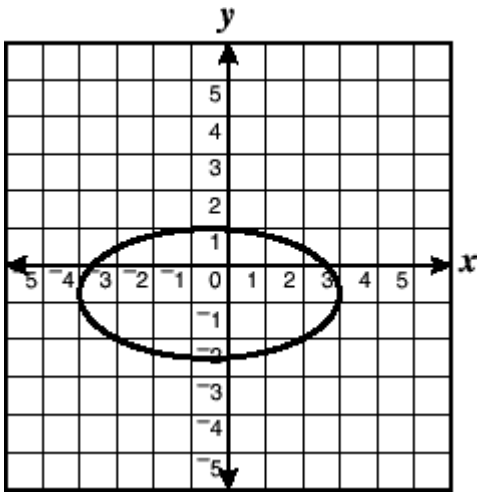

G

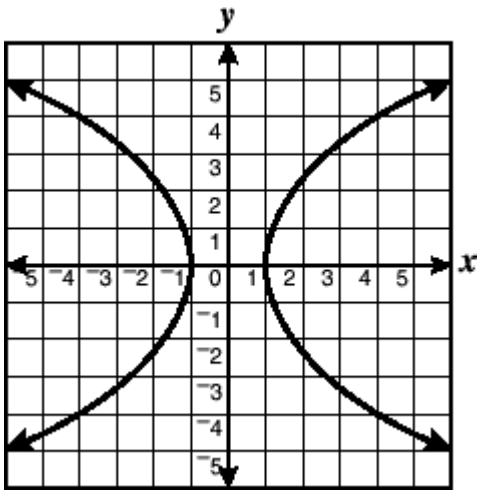

H

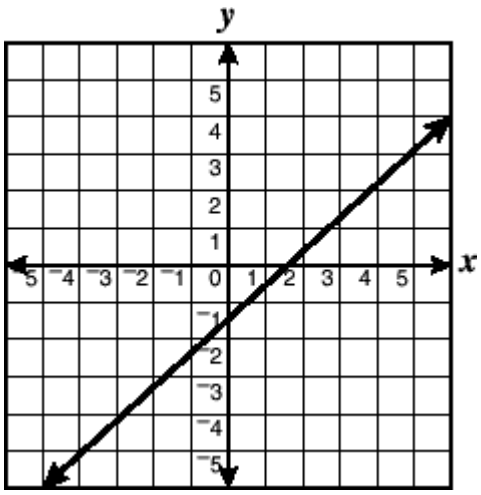

J

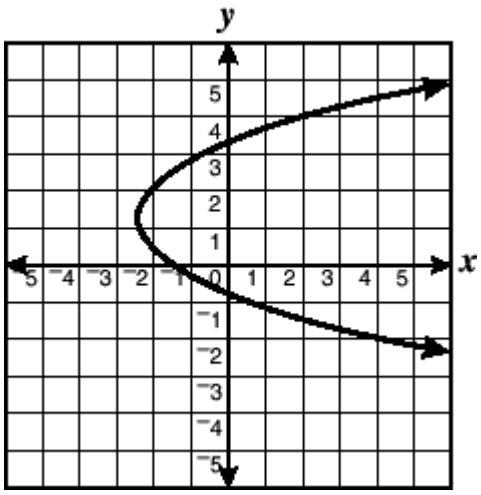

- No answer selected -

Start over, please!

This page is maintained by Steve Gagnon.

Citation and linking information